OG0-021 Q&As

ArchiMate 2 Part 1 Examination

Pass The Open Group OG0-021 Exam with 100% Guarantee

Free Download Real Questions & Answers **PDF** and **VCE** file from:

https://www.passapply.com/OG0-021.html

100% Passing Guarantee
100% Money Back Assurance

Following Questions and Answers are all new published by The Open Group Official Exam Center

Instant Download After Purchase
100% Money Back Guarantee
365 Days Free Update
800,000+ Satisfied Customers

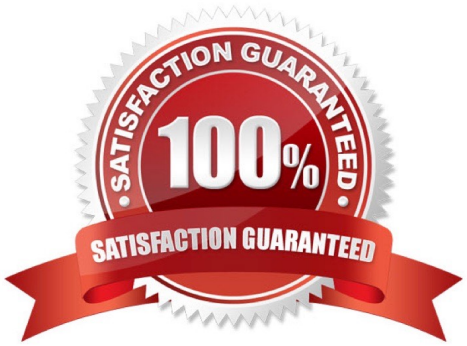

QUESTION 1

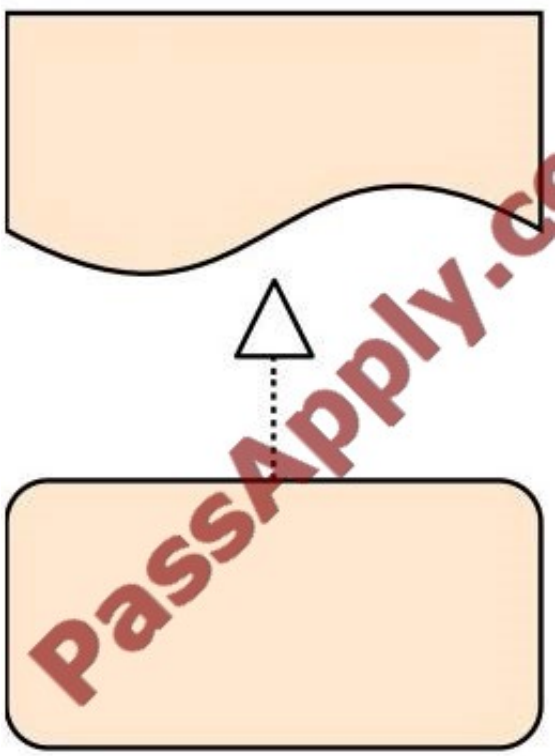

Consider the following diagram: Which of the following best describes what this diagram represents?

A. A work package that realizes a deliverable

B. A business process that realizes a representation

C. A work package that realizes a gap

D. A plateau that realizes a gap

Correct Answer: A

QUESTION 2

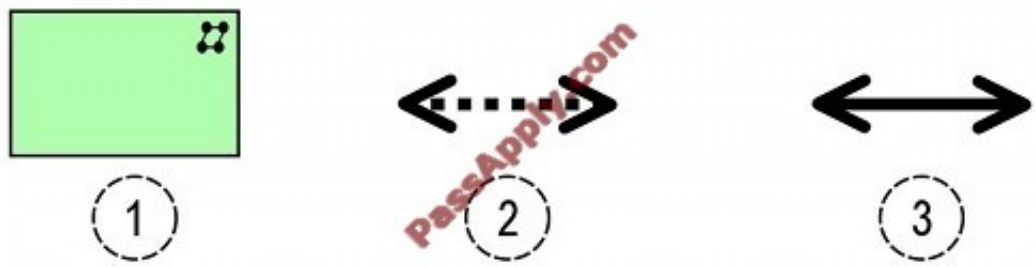

Consider the following three graphical notations:

Which of the three graphical notations represent the concept of a network?

A. Only notation 1 represents the network concept

B. Only notation 2 represents the network concept

C. Notations 1 and 3 represent the network concept

D. All three notations represent the network concept

Correct Answer: C

QUESTION 3

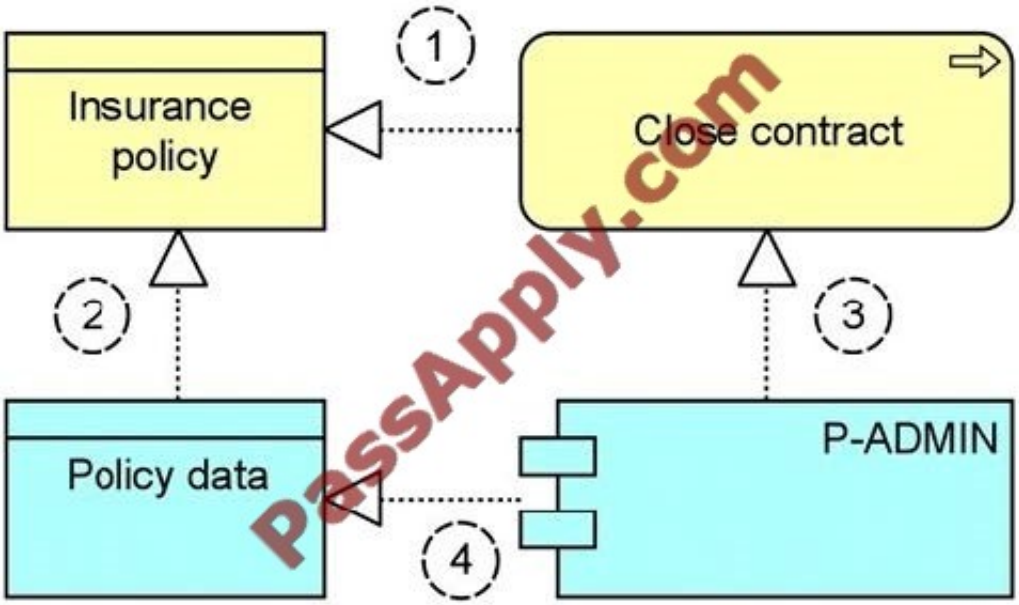

Consider the following diagram:

Which of the numbered relationships is correct according to the ArchiMate metamodel?

A. Number 1

B. Number 2

C. Number 3

D. Number 4

Correct Answer: B

QUESTION 4

Which of the following best describes how ArchiMate core elements can be related to motivation elements?

A. Core elements realize requirements and, indirectly, principles and goals

B. Core elements can be assigned to motivation elements

C. Core elements influence requirements, constraints, principles and goals

D. Core elements realize drivers and, indirectly, requirements, constraints, principles and goals

Correct Answer: A

QUESTION 5

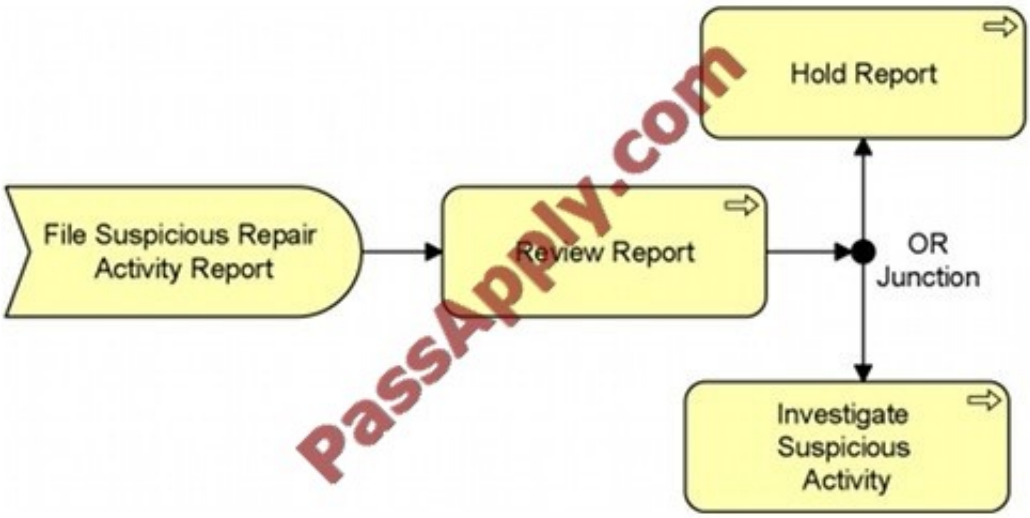

The PRO-FIT automobile insurance division of ArchiSurance instructs its employees to watch carefully for claims that may be fraudulent, and to file a Suspicious Activity Report if they suspect fraud. Consider the following diagram that describes how PRO-FIT reacts when its employees suspect fraud:

Which of the following statements is expressed by the diagram?

A. Investigations of suspicious activity can be triggered by report reviews

B. Suspicious Repair Activity Reports are reviewed before they are filed

C. Suspicious Repair Activity Report Filed is the process that always occurs first

D. The same people file reports and review them

Correct Answer: A

QUESTION 6

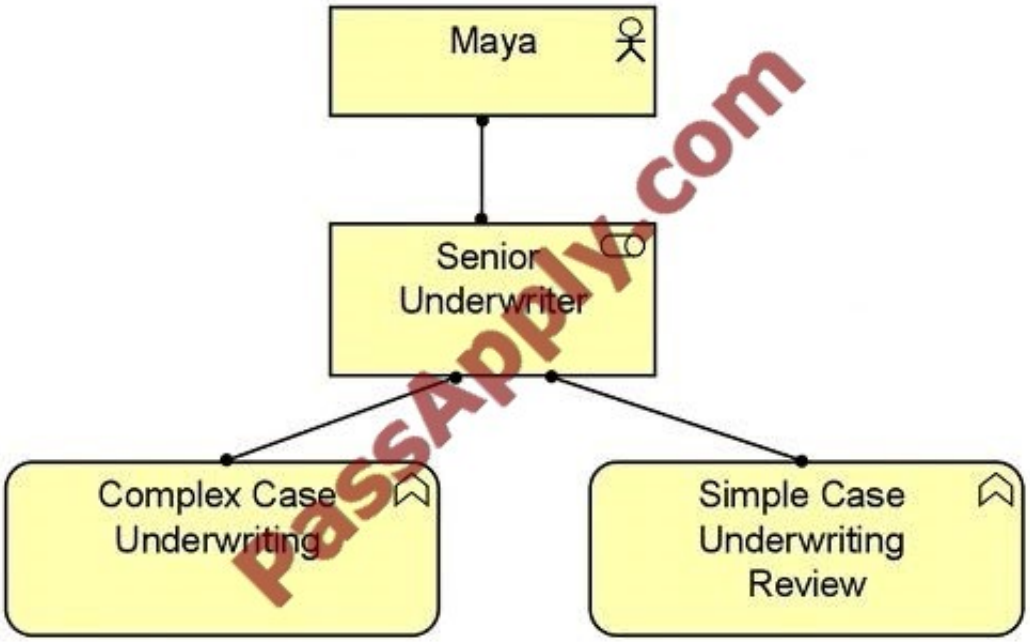

Maya has been working for ArchiSurance for five years. The following diagram describes her responsibilities: Which of the following answers best interprets the diagram?

A. Maya works with the Senior Underwriter who works directly on complex cases and reviews simple cases

B. Maya supervises a Senior Underwriter who works directly on complex cases and reviews simple cases

C. In her Senior Underwriter role, Maya supervises separate teams that work directly on complex cases and review simple ones

D. In her Senior Underwriter role, Maya works directly on complex cases and reviews simple cases

Correct Answer: D

QUESTION 7

The team of business architects at ArchiSurance wants to tailor ArchiMate to the specific needs and characteristics of their organization.

Which of the following options to tailor the language is not advisable?

A. Select a subset of the ArchiMate concepts and relationships

B. Add new organization-specific concepts and relationships to the business layer metamodel

C. Define organization-specific specializations of existing business layer concepts

D. Add organization-specific attributes to existing business layer concepts

Correct Answer: B

QUESTION 8

The Project viewpoint is primarily used to model the management of architecture change.

Which one of the following cannot be shown in a Project view?

A. Resourcing of projects

B. The main differences between the baseline and the target architecture

C. The motivation for projects

D. The results produced by different projects

Correct Answer: B

QUESTION 9

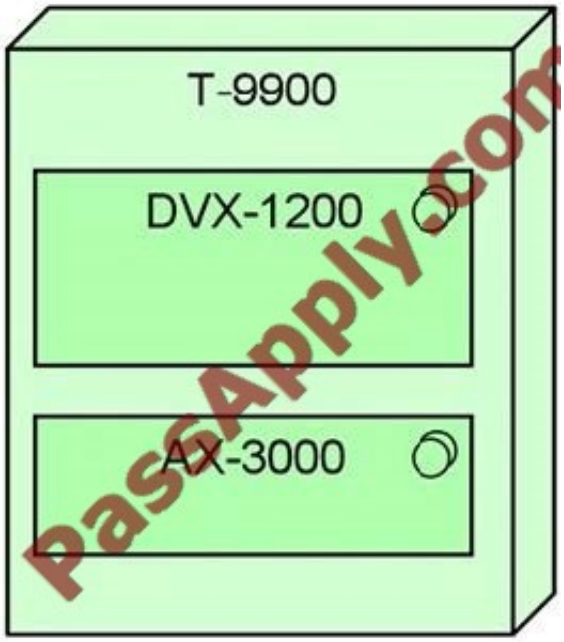

The diagram below shows key elements of the configuration of ArchiSurance\\'s newest and most powerful high-end server, which is a model T-9900: Which of the following descriptions of the configuration is most consistent with the diagram?

A. The T-9900 is fitted with a DVX-1200 cooling system and and AX-3000 onboard disk array

B. The T-9900 is running PRO-FIT\\'s custom, internally-developed DVX-1200 software for enterprise risk analysis and is fitted with an AX-3000 onboard disk array

C. The T-9900 node is running DVX-1200 middleware and the AX-3000 operating system software

D. The T-9900 is an assembly of DVX-1200 processing units and AX-3000 high-speed memory arrays

Correct Answer: C

QUESTION 10

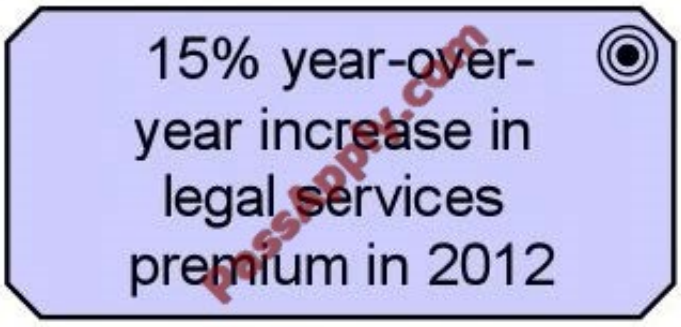

Consider the following symbol, which represents information about a transformation project at ArchiSurance. Note that premium in this context means the total revenue ArchiSurance receives from legal services insurance premium payments:

Which of the following statements correctly expresses the meaning of the symbol?

A. ArchiSurance has attributed a 15% increase in premium to the transformation project in

B. The increased premium revenue created by completion of the transformation project will motivate significant change in the ArchiSurance Legally Yours division

C. ArchiSurance has set a goal to increase legal services premium by 15% in 2012, as compared to the previous year

D. ArchiSurance has a requirement to increase legal services premium by 15% in 2012

Correct Answer: C

QUESTION 11

Which standard ArchiMate viewpoint focuses on the (internal) structure of a company, a department, or a network of companies, and identifies authorities and responsibilities?

A. Actor Co-operation viewpoint

B. Organizational viewpoint

C. Business Function viewpoint

D. Business Process Co-operation viewpoint

Correct Answer: B

QUESTION 12

Which of the following best describes why ArchiMate supports specialization of concepts?

A. It is the only way to model enterprise architecures that are useable and easy to communicate to the stakeholders

B. It is needed to represent the same concept on different viewpoints

C. It provides extra flexibility, enabling users to customize the language to their own preferences and needs, while

maintaining the underlying precise definition of the concepts

D. It is allowed because without this mechanism it would be impossible to add attributes to ArchiMate concepts and relations

Correct Answer: C

Latest OG0-021 Dumps OG0-021 Study Guide OG0-021 Braindumps

To Read the Whole Q&As, please purchase the Complete Version from Our website.

Try our product !

100% Guaranteed Success
100% Money Back Guarantee
365 Days Free Update
Instant Download After Purchase
24x7 Customer Support
Average 99.9% Success Rate
More than 800,000 Satisfied Customers Worldwide
Multi-Platform capabilities - Windows, Mac, Android, iPhone, iPod, iPad, Kindle

We provide exam PDF and VCE of Cisco, Microsoft, IBM, CompTIA, Oracle and other IT Certifications.
You can view Vendor list of All Certification Exams offered:

https://www.passapply.com/allproducts

Need Help

Please provide as much detail as possible so we can best assist you.
To update a previously submitted ticket:

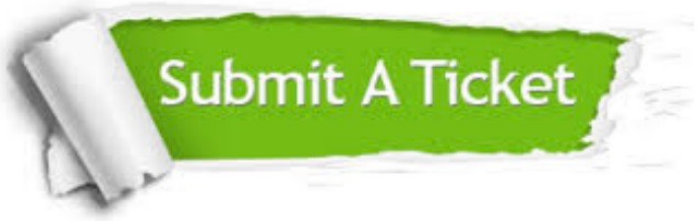

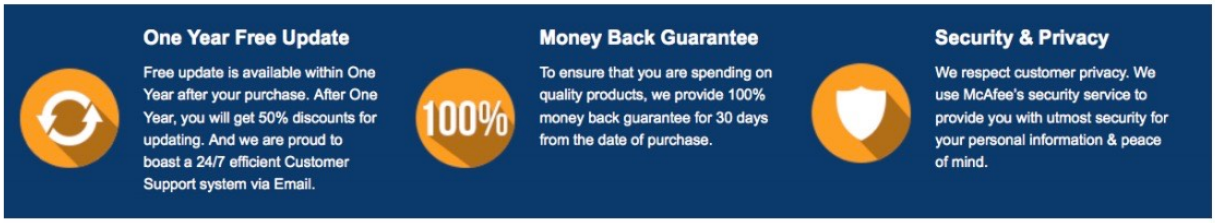

Any charges made through this site will appear as Global Simulators Limited.
All trademarks are the property of their respective owners.
Copyright © passapply, All Rights Reserved.