OG0-023 Q&As

ArchiMate 2 Combined Part 1 and 2 Examination

Pass The Open Group OG0-023 Exam with 100% Guarantee

Free Download Real Questions & Answers **PDF** and **VCE** file from:

https://www.passapply.com/og0-023.html

100% Passing Guarantee
100% Money Back Assurance

Following Questions and Answers are all new published by The Open Group Official Exam Center

Instant Download After Purchase
100% Money Back Guarantee
365 Days Free Update
800,000+ Satisfied Customers

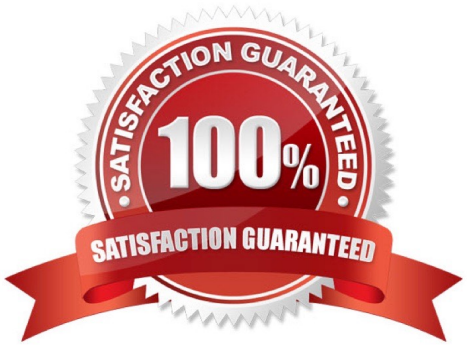

QUESTION 1

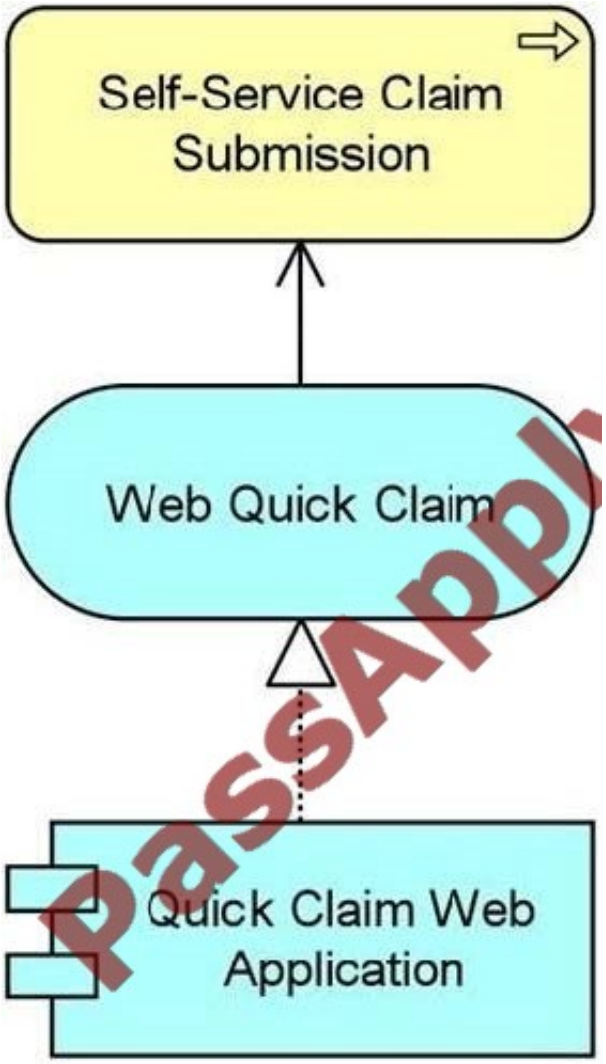

Consider the following ArchiMate diagram:

Which ArchiMate Layers are represented by concepts in this diagram?

A. Business and Technology

B. Business and Application

C. Application and Infrastructure

D. Process and Software

Correct Answer: B

QUESTION 2

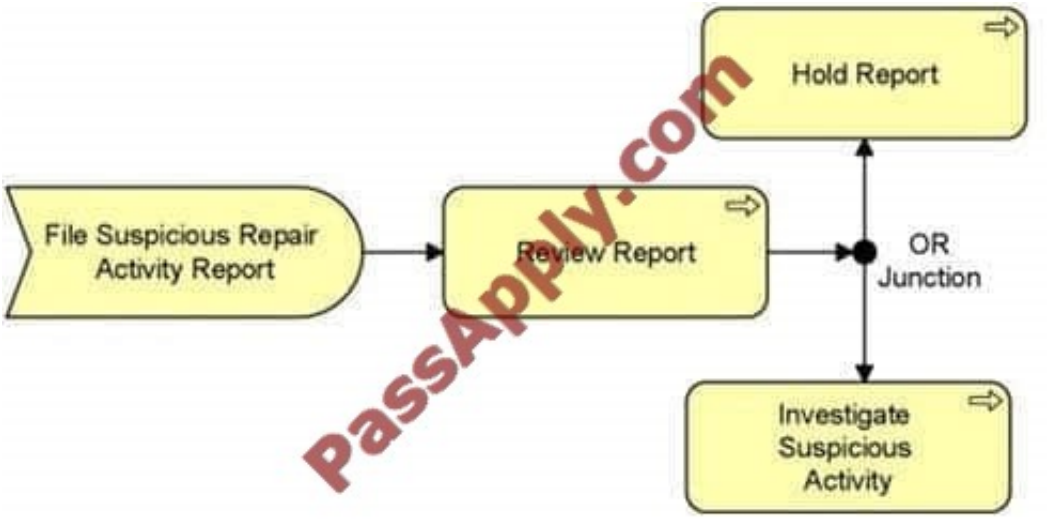

The PRO-FIT automobile insurance division of ArchiSurance instructs its employees to watch carefully for claims that may be fraudulent, and to file a Suspicious Activity Report if they suspect fraud. Consider the following diagram that describes how PRO-FIT reacts when its employees suspect fraud:

Which of the following statements is expressed by the diagram?

A. Investigations of suspicious activity can be triggered by report reviews

B. Suspicious Repair Activity Reports are reviewed before they are filed

C. Suspicious Repair Activity Report Filed is the process that always occurs first

D. The same people file reports and review them

Correct Answer: A

QUESTION 3

ArchiMate is a visual modeling language for enterprise architecture.

Which of the following answers best describes the primary reason for developing an enterprise architecture?

A. To support an organization in aligning its business structure, business processes, and information systems with its strategic goals

B. To simplify the information systems within an organization and make them more efficient

C. To enable an organization to proactively develop the best knowledge and expertise to support its IT and business process portfolio

D. To ensure that the organization as a whole sees the value of its information systems

Correct Answer: A

QUESTION 4

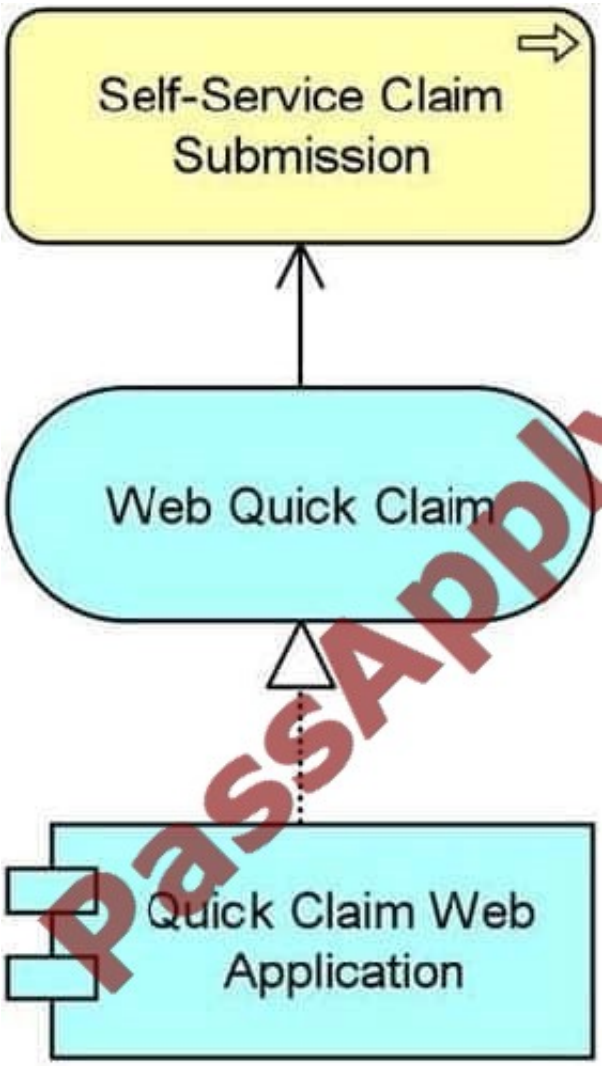

Consider the following ArchiMate diagram:

Which ArchiMate Layers are represented by concepts in this diagram?

A. Business and Technology

B. Business and Application

C. Application and Infrastructure

D. Process and Software

Correct Answer: B

QUESTION 5

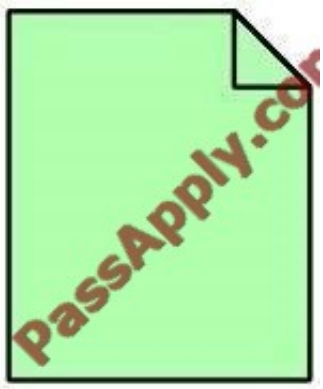

Consider the following symbol:

Which of the following best describes what this symbol represents?

A. A modular, deployable, and replaceable part of a software system that encapsulates its behavior and data and exposes these through a set of interfaces

B. A perceptible form of the information carried by a business object

C. A physical piece of data used or produced in software development, or by system deployment and operation

D. A software environment for specific types of components and objects that are deployed on it

Correct Answer: C

Latest OG0-023 Dumps OG0-023 PDF Dumps OG0-023 Practice Test

To Read the Whole Q&As, please purchase the Complete Version from Our website.

Try our product !

100% Guaranteed Success
100% Money Back Guarantee
365 Days Free Update
Instant Download After Purchase
24x7 Customer Support
Average 99.9% Success Rate
More than 800,000 Satisfied Customers Worldwide
Multi-Platform capabilities - Windows, Mac, Android, iPhone, iPod, iPad, Kindle

We provide exam PDF and VCE of Cisco, Microsoft, IBM, CompTIA, Oracle and other IT Certifications.
You can view Vendor list of All Certification Exams offered:

https://www.passapply.com/allproducts

Need Help

Please provide as much detail as possible so we can best assist you.
To update a previously submitted ticket:

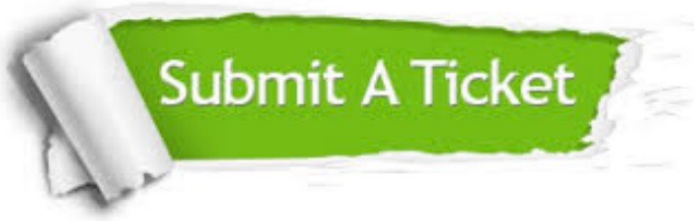

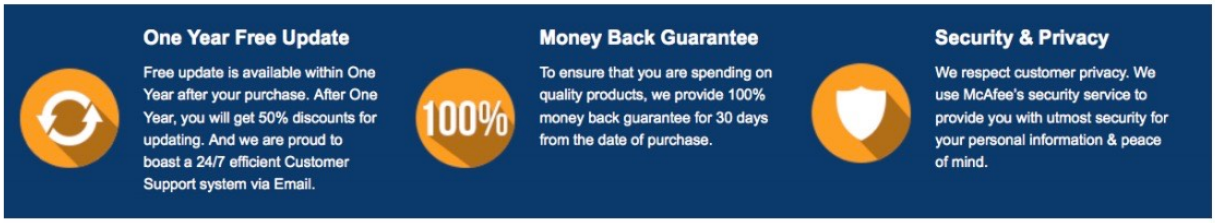

Any charges made through this site will appear as Global Simulators Limited.
All trademarks are the property of their respective owners.
Copyright © passapply, All Rights Reserved.