C2170-051 Q&As

IBM i2 Analyst\'s Notebook V8.9

Pass IBM C2170-051 Exam with 100% Guarantee

Free Download Real Questions & Answers **PDF** and **VCE** file from:

https://www.passapply.com/c2170-051.html

100% Passing Guarantee
100% Money Back Assurance

Following Questions and Answers are all new published by IBM Official Exam Center

Instant Download After Purchase
100% Money Back Guarantee
365 Days Free Update
800,000+ Satisfied Customers

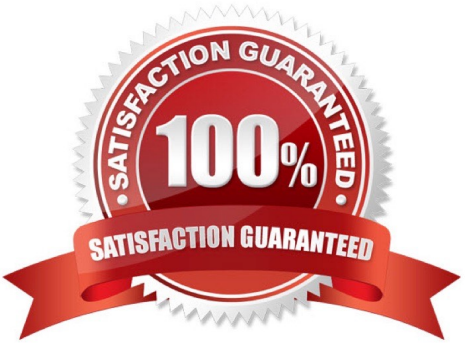

QUESTION 1

Which of the following can locate matching entities of any type, with identical spellings, but containing spaces, tabs or case differences?

A. Label Matching

B. Smart Matching

C. Previously Linked Matches

D. Smart Matching Against Selection

Correct Answer: A

QUESTION 2

A researcher wants to move a Legend to another area on a chart. How can the Legend be moved to the new area?

A. Right-click and drag.

B. Hold the Ctrl key and drag.

C. Change the Legend Properties to "Free".

D. Click the Edit button within Legend Items.

Correct Answer: C

QUESTION 3

Which Analyst\\'s Notebook chart shows a wiring height called "Previous Event Frame" for the segment between Meeting 1 and Meeting 2?

A.

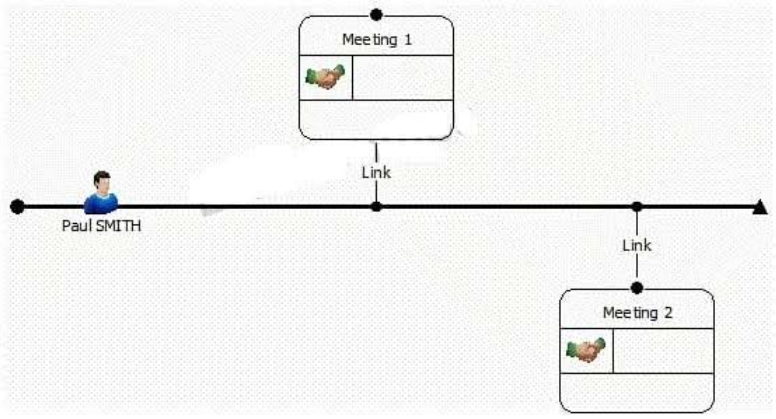
Meeting 1
Link
Paul SMITH
Link
Meeting 2

B.

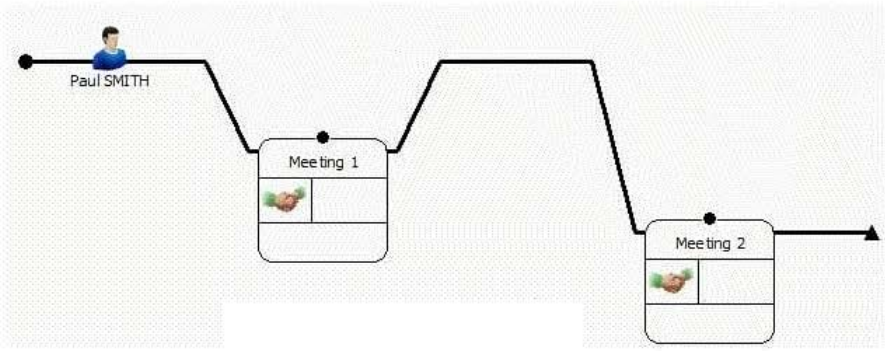
Paul SMITH
Meeting 1
Meeting 2

C.

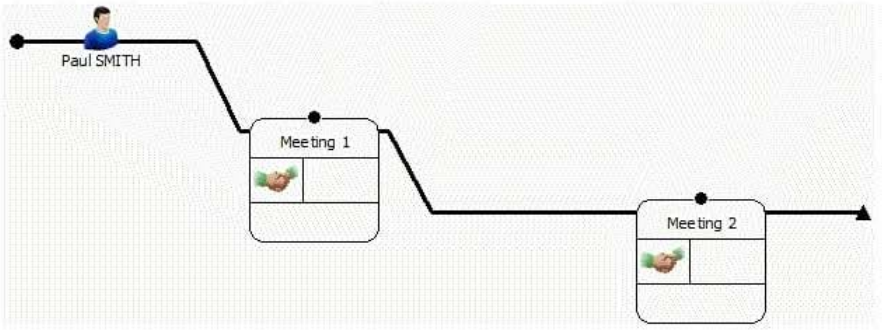
Paul SMITH
Meeting 1
Meeting 2

D.

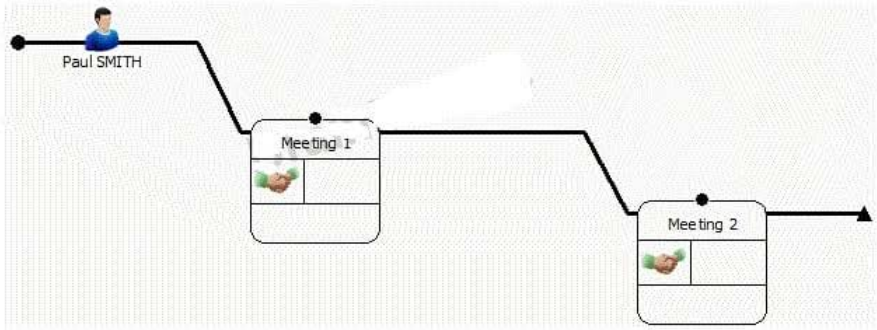
Paul SMITH
Meeting 1
Meeting 2

A. Exhibit A

B. Exhibit B

C. Exhibit C

D. Exhibit D

Correct Answer: D

QUESTION 4

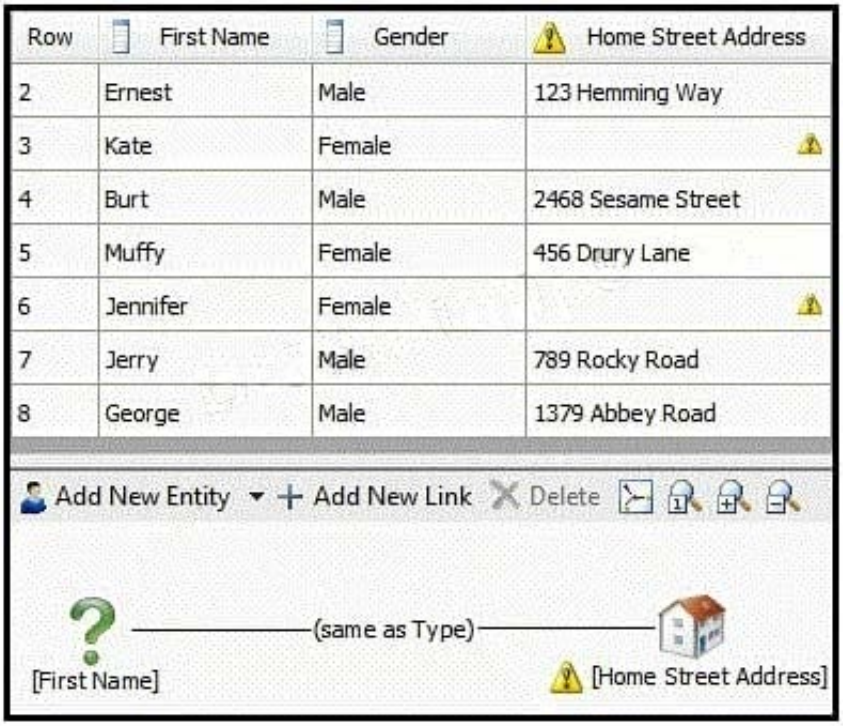

Review the following screenshot of an import, where blank values have been detected:

Row	First Name	Gender	Home Street Address
2	Ernest	Male	123 Hemming Way
3	Kate	Female	
4	Burt	Male	2468 Sesame Street
5	Muffy	Female	456 Drury Lane
6	Jennifer	Female	
7	Jerry	Male	789 Rocky Road
8	George	Male	1379 Abbey Road

Which of the following is NOT an option to address the warning message?

A. Do not create the entity.

B. Create the entity with a blank identity.

C. Create the entity and assign a specified identity.

D. Create the entity and assign each identity individually.

Correct Answer: D

QUESTION 5

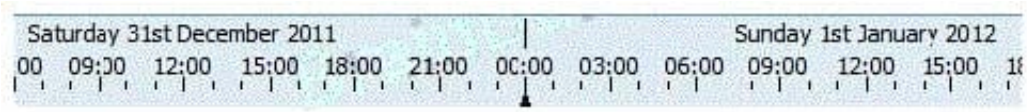

An analyst is creating a timeline chart showing key events in the correct sequence. Above one of the events, the time

bar looks like this:

What does the black triangle indicate?

A. There is an ordered item on the chart with a date only.

B. There is a controlling item on the chart with a date only.

C. There is an ordered item on the chart with a date and time.

D. There is a controlling item on the chart with a date and time.

Correct Answer: D

C2170-051 VCE Dumps C2170-051 Exam Questions C2170-051 Braindumps